TELLING TIME
Practice Sheets

TO THE 5 MINUTES/HALF HOUR

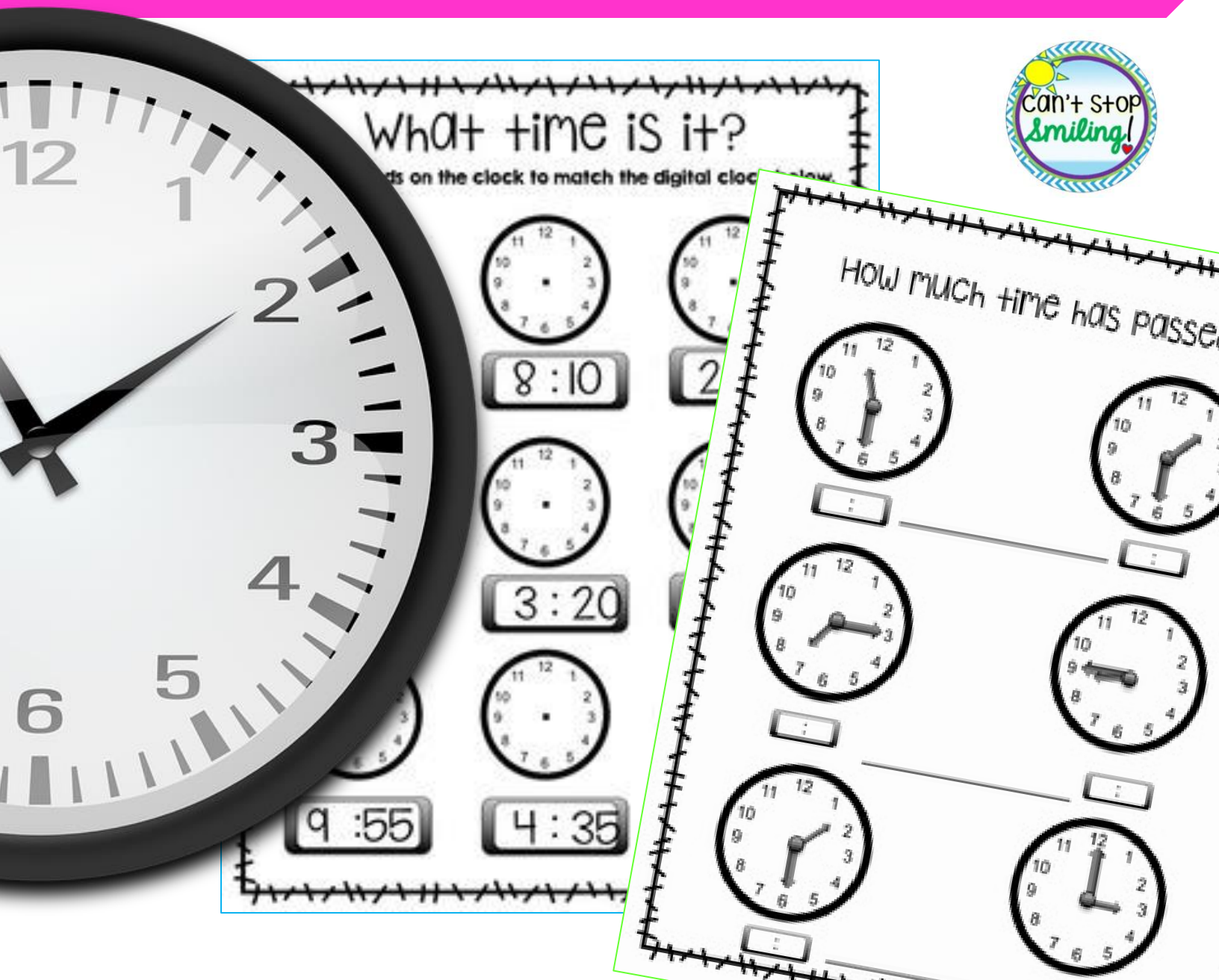

Can't Stop Smiling!

What time is it?

To the hour & half hour

Draw hands on the clock to match the digital clock below.

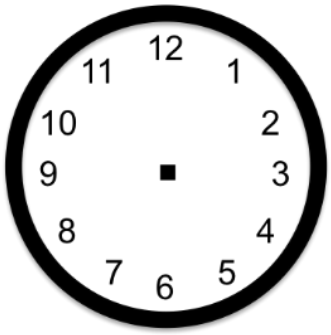

5 :00

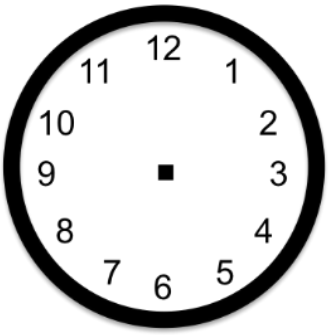

7 :30

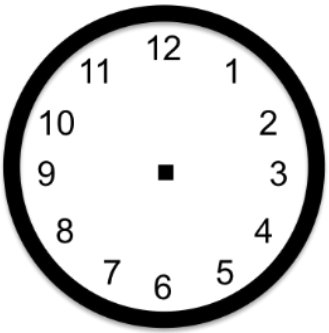

3:00

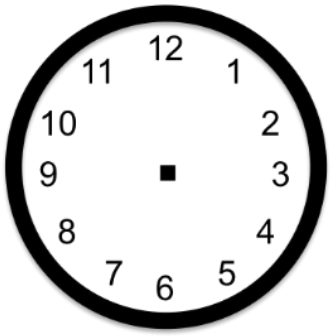

12 :30

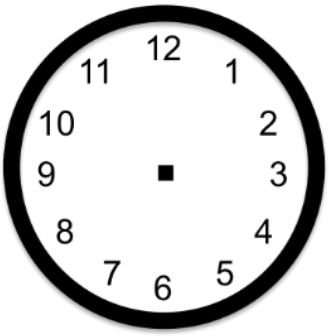

6 : 00

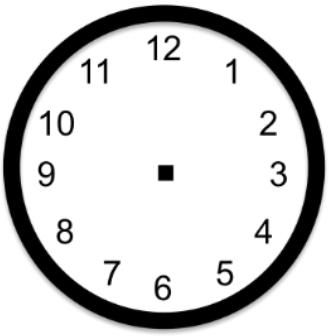

11 :30

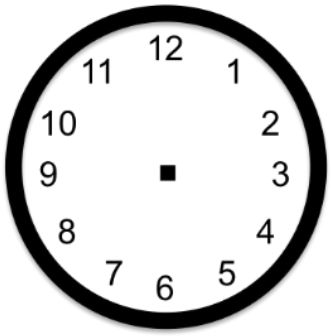

9 :00

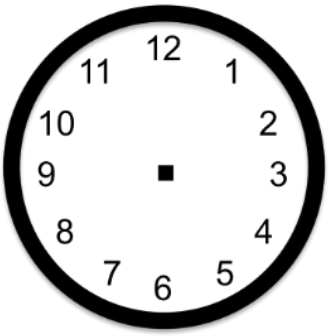

4 : 30

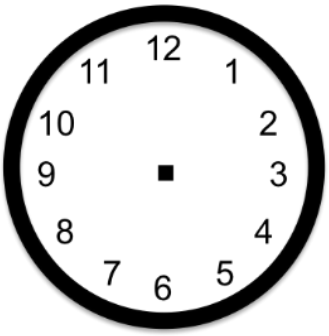

1 :30

©Can't Stop Smiling

What time is it?

To the 15 minutes

Draw hands on the clock to match the digital clock below.

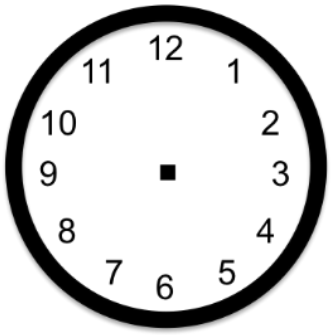

1:00

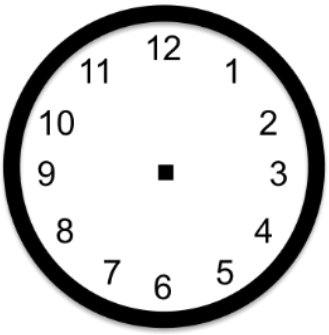

4:15

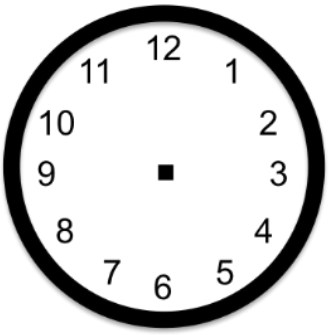

12:30

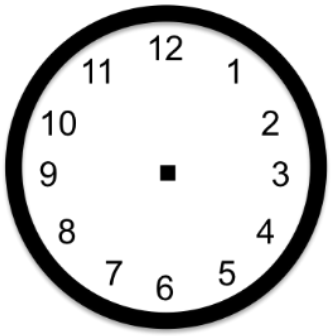

9:15

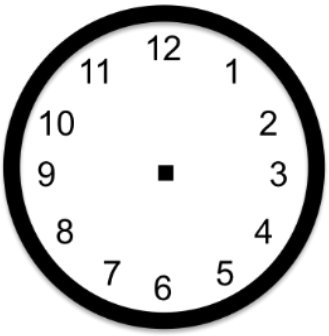

7:45

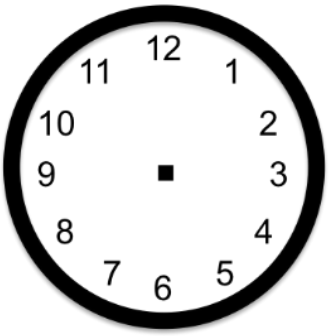

4:00

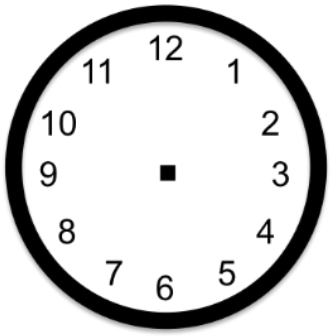

6:15

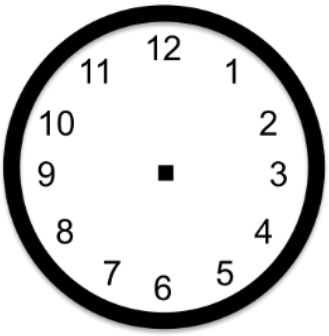

11:45

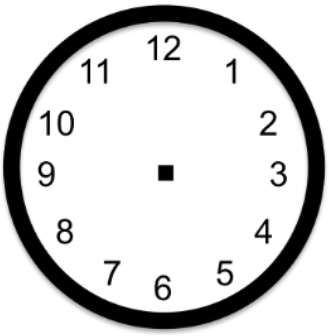

9:30

©Can't Stop Smiling

What time is it?

To the 5 minutes

Draw hands on the clock to match the digital clock below.

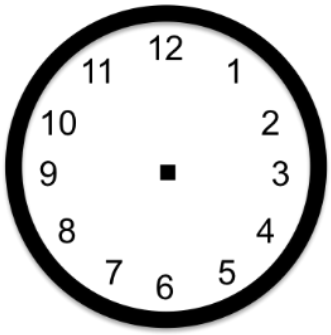

6 :25

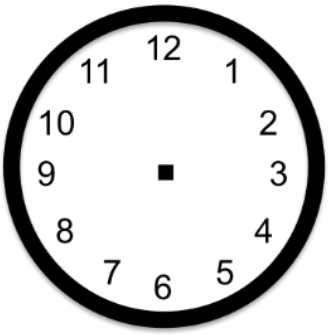

8 :10

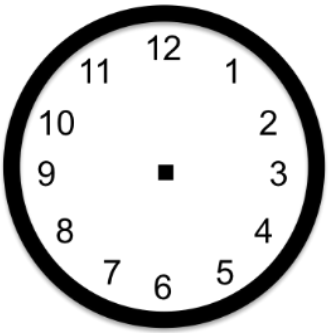

2 :05

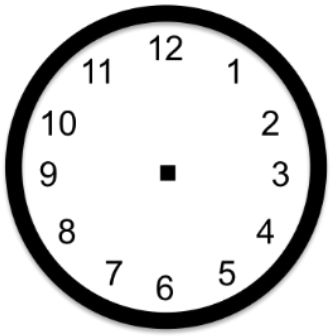

11 :40

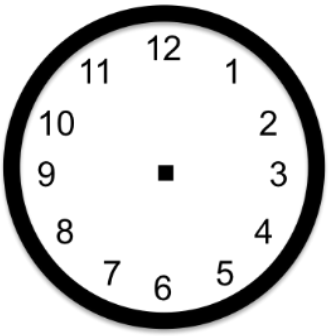

3 : 20

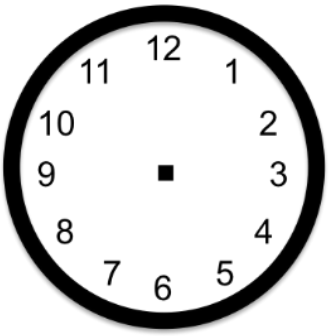

7 :50

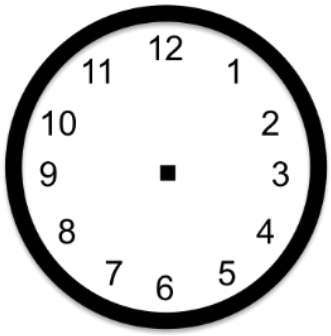

9 :55

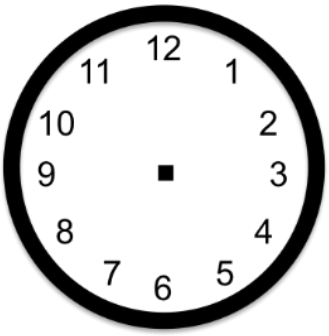

4 : 35

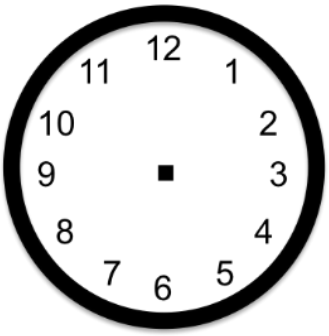

1 :25

©Can't Stop Smiling

What time is it?

To the hour & half hour

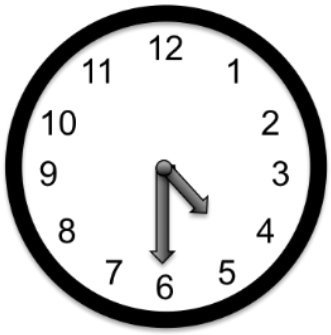

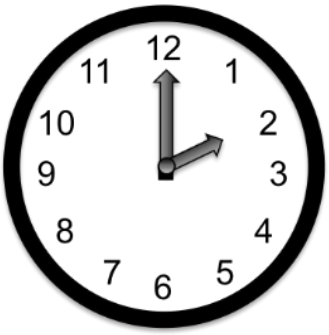

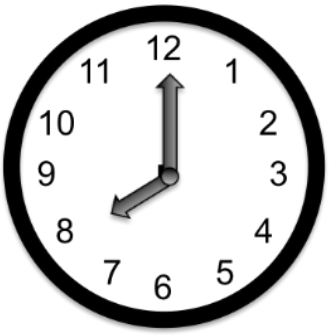

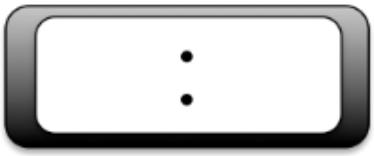

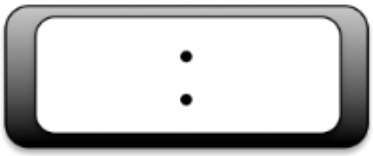

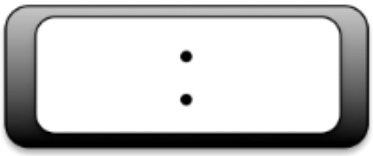

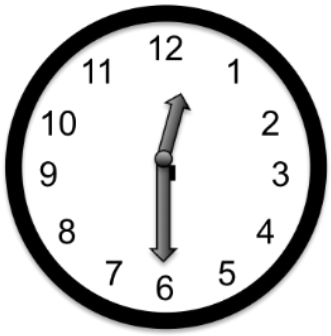

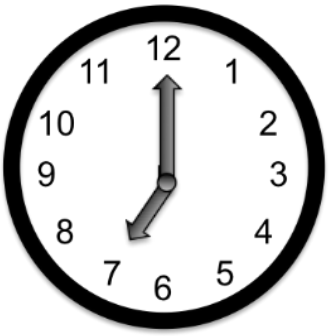

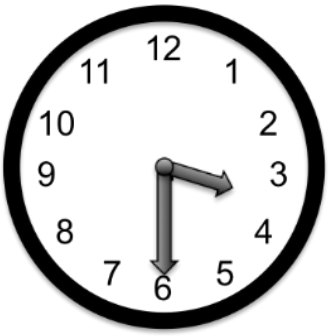

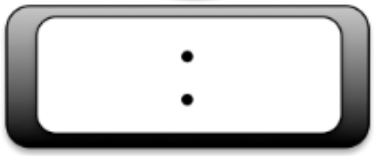

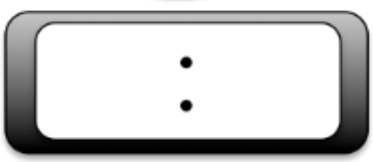

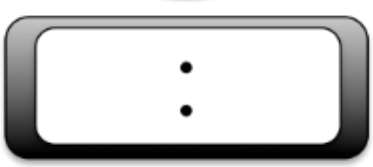

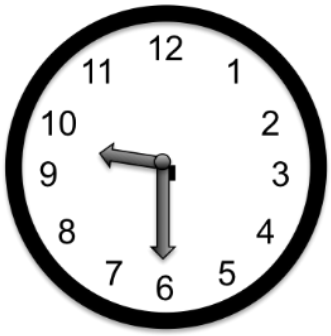

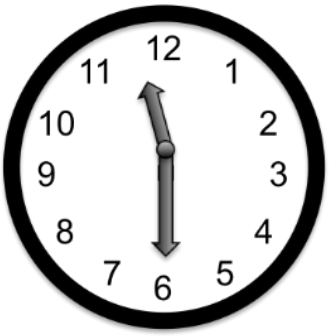

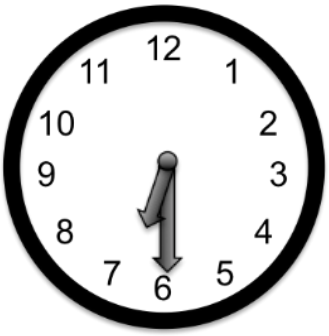

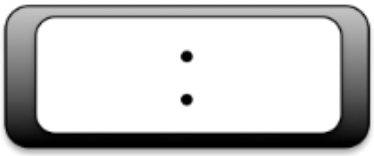

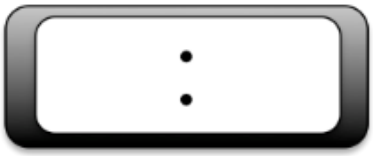

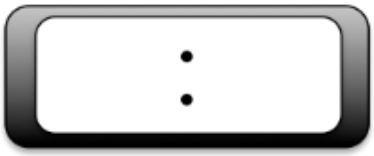

Write the digital time on the clocks below.

©Can't Stop Smiling

What time is it?

To the hour & half hour

Write the digital time on the clocks below.

answers

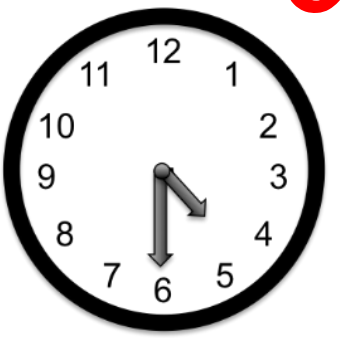

4 : 30

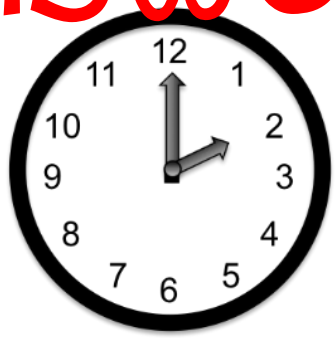

2 : 00

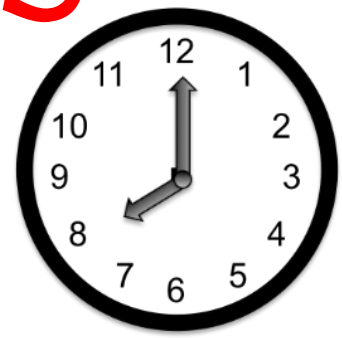

8 : 00

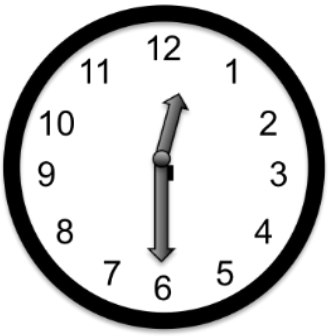

12 : 30

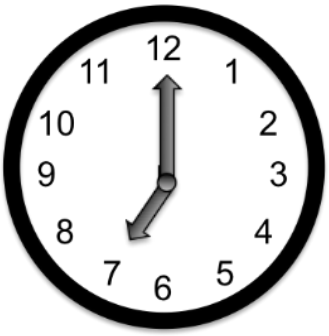

7 : 00

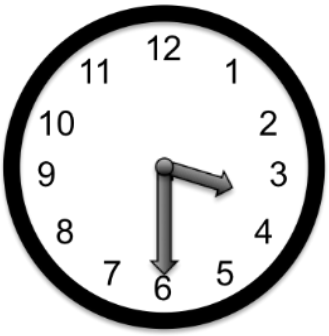

3 : 30

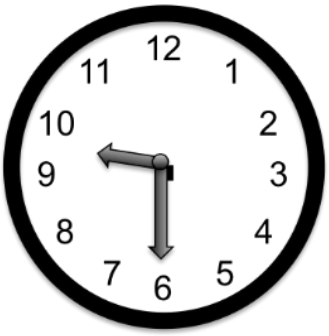

9 : 30

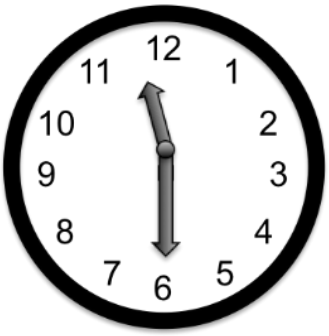

11 : 30

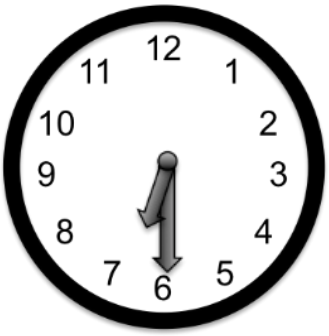

6 : 30

©Can't Stop Smiling

What time is it?

To the 15 minutes

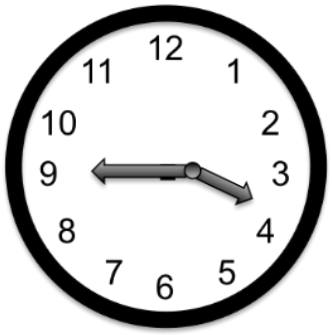

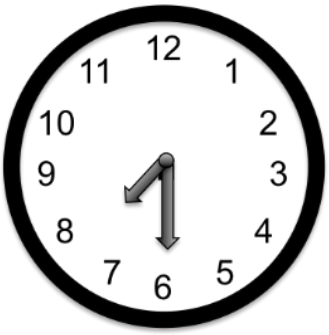

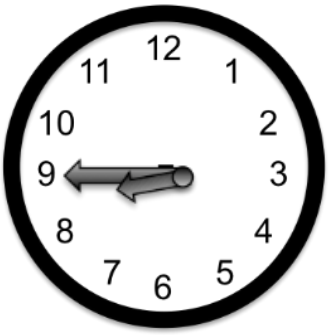

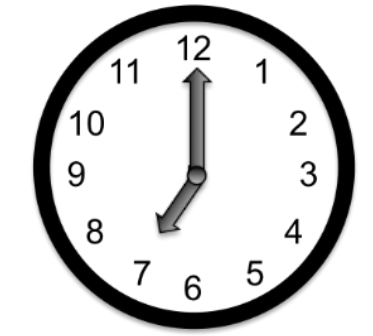

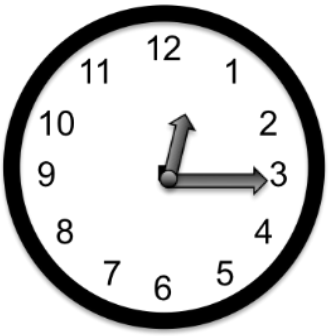

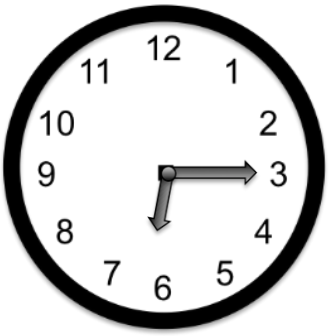

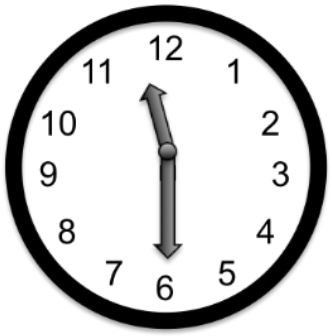

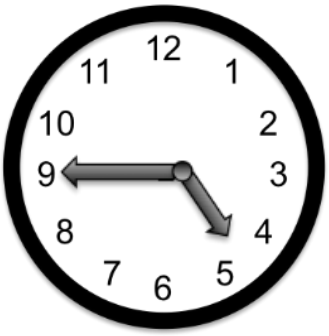

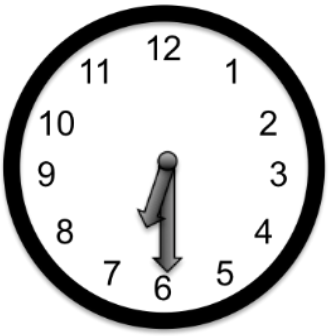

Write the digital time on the clocks below.

©Can't Stop Smiling

What time is it?

To the 15 minutes

answers

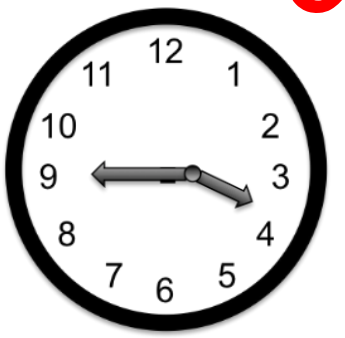

Write the digital time on the clocks below.

3 :45

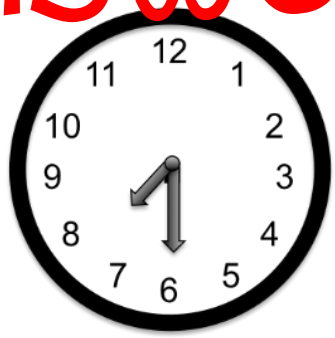

7 :30

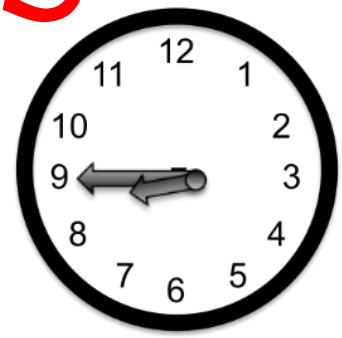

8 :45

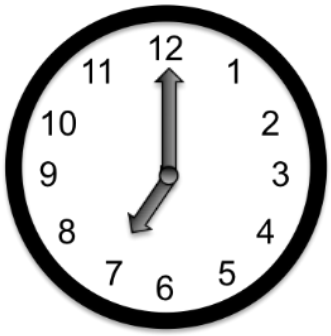

7 :00

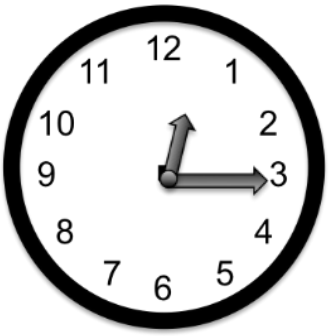

12 : 15

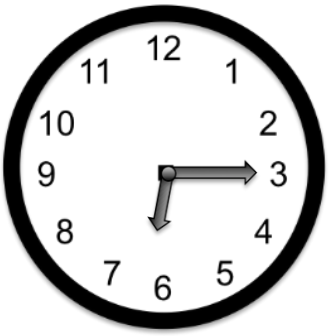

6 :15

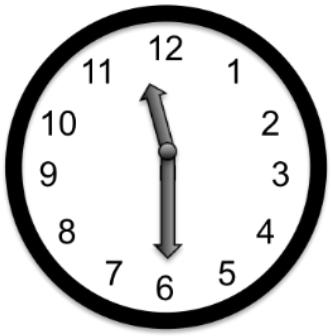

11 :30

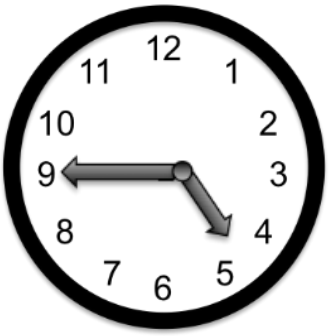

4 :45

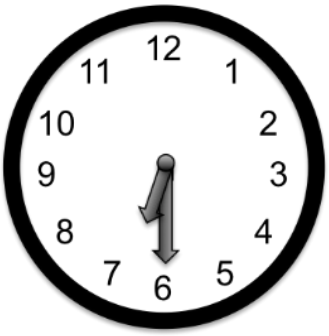

6 :30

©Can't Stop Smiling

What time is it?

To the 5 minutes

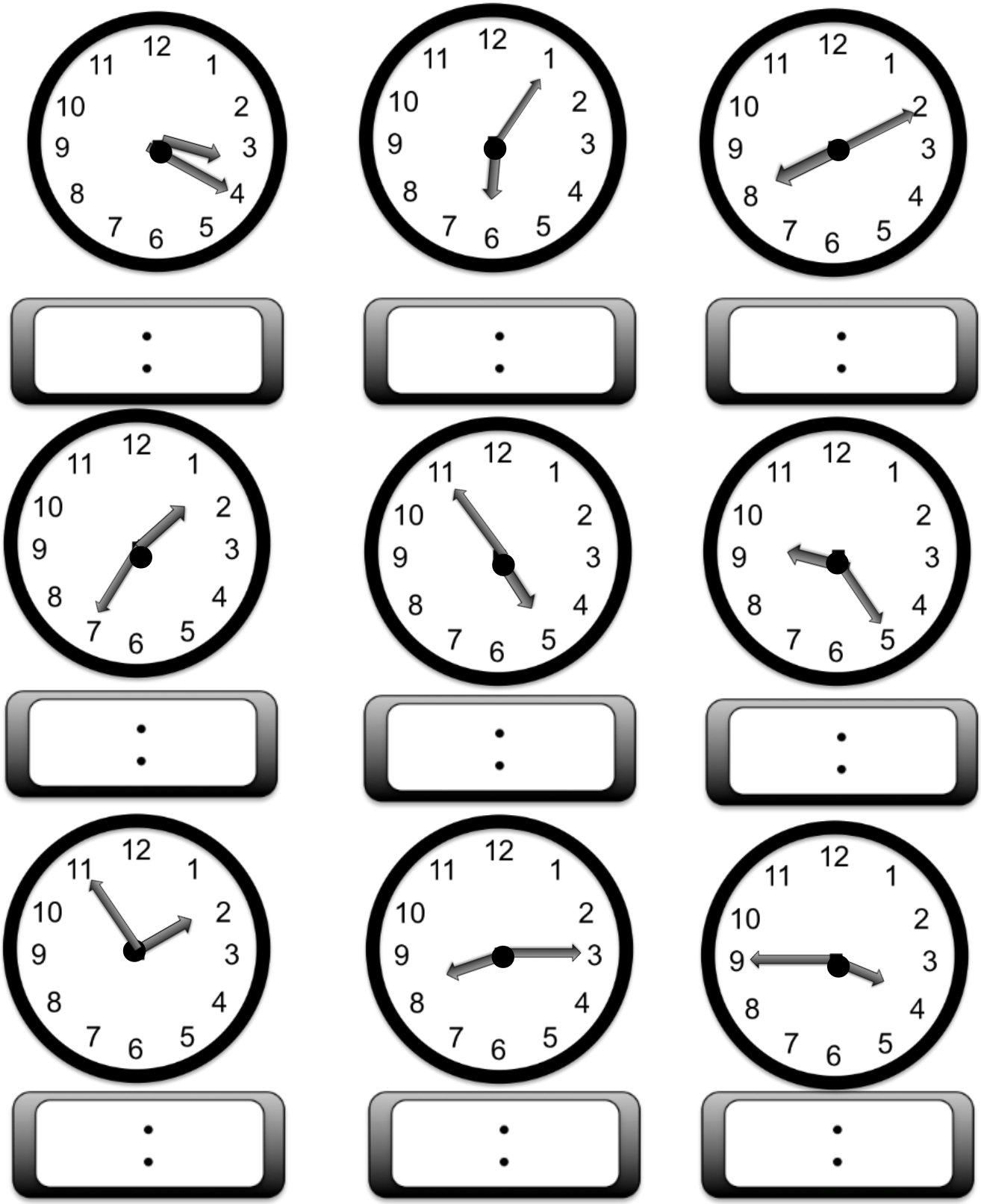

Write the digital time on the clocks below.

©Can't Stop Smiling

What time is it?

To the 5 minutes

answers

Write the digital time on the clocks below.

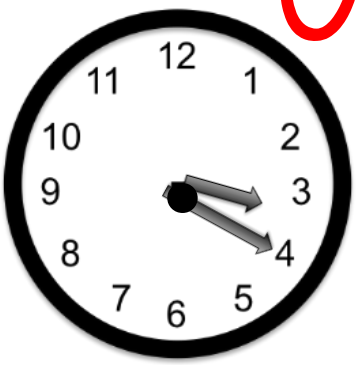

3 :20

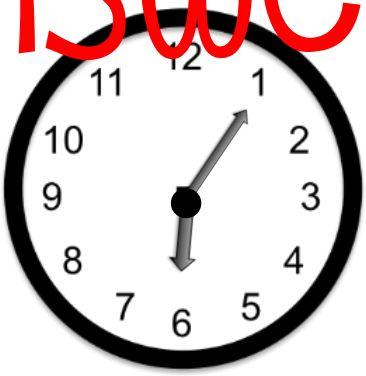

6 :05

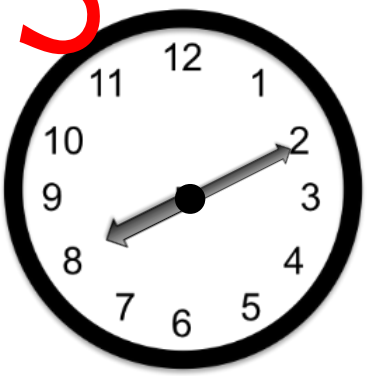

8 : 10

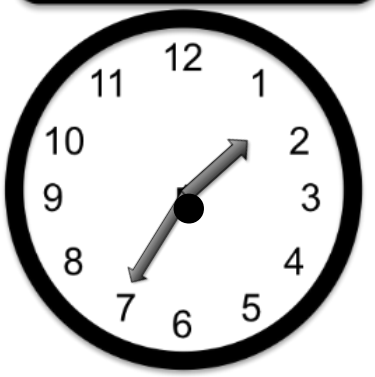

1 : 35

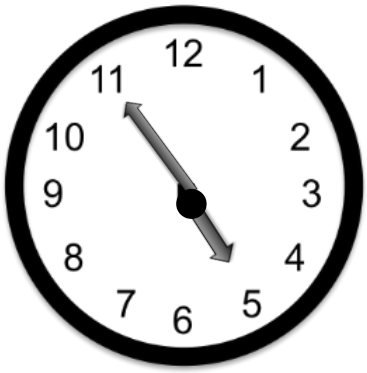

4 :55

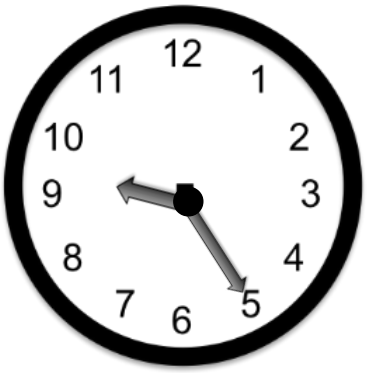

9 :25

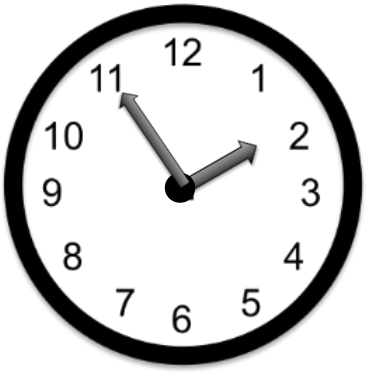

1 : 55

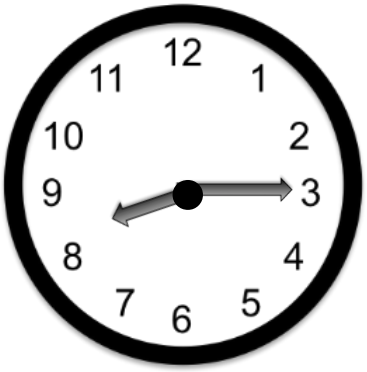

8 :15

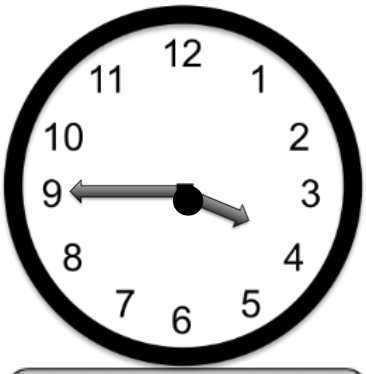

3 : 45

©Can't Stop Smiling

To the 15 minutes

How do we **say** what time it is?

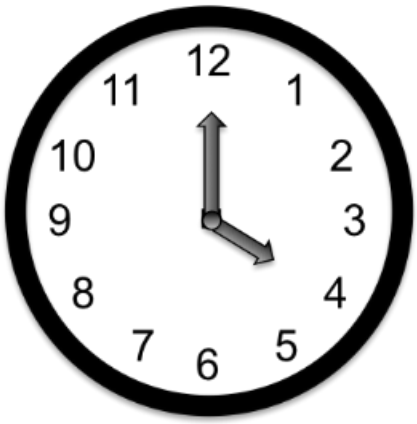

_____

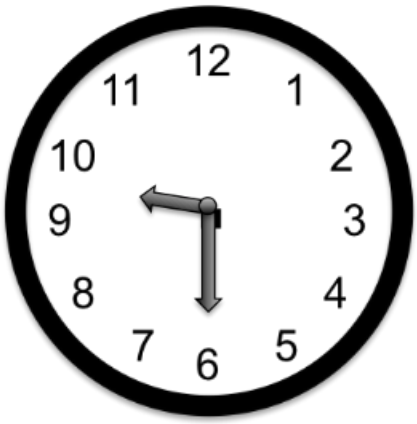

_____

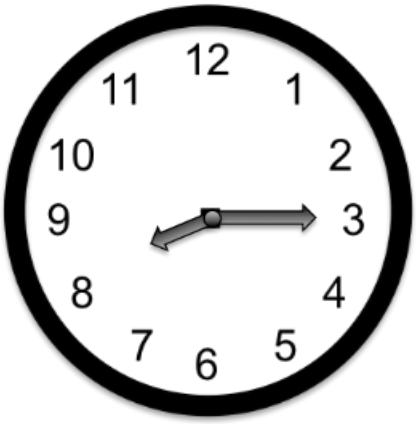

_____

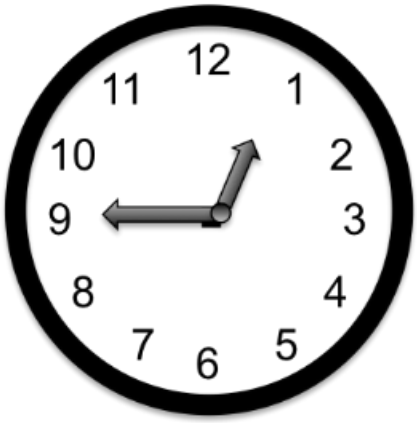

_____

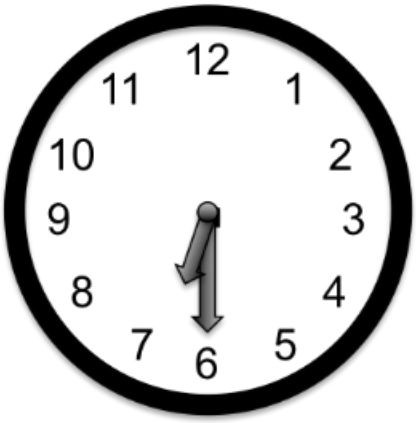

_____

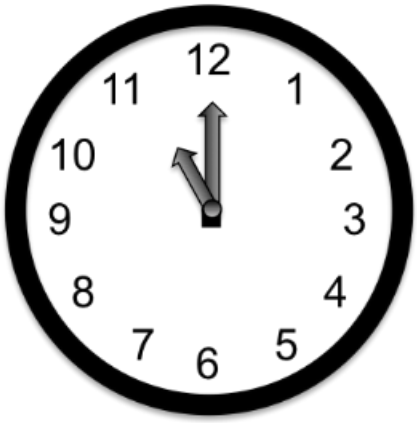

_____

©Can't Stop Smiling

How do we **say** what time it is?

answers

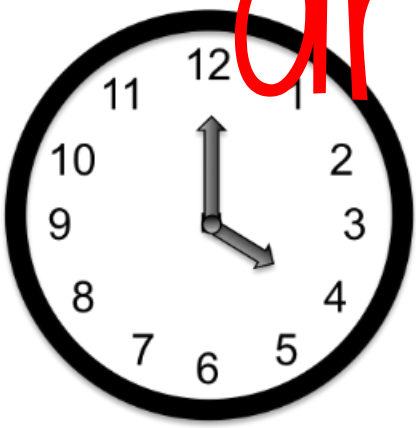

4 o'clock

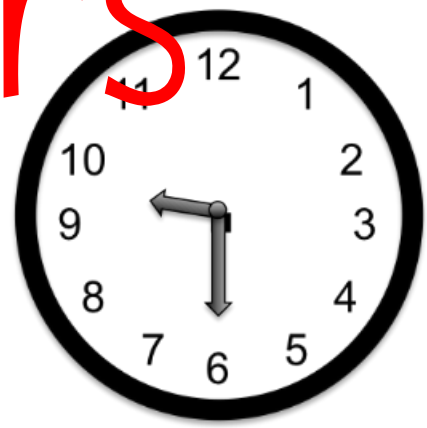

Half past nine or
30 minutes past 9

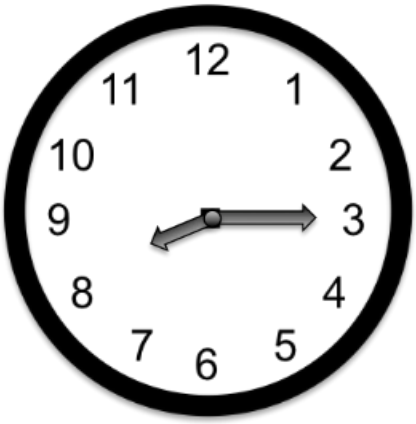

Quarter past 8 or
15 minutes past 8

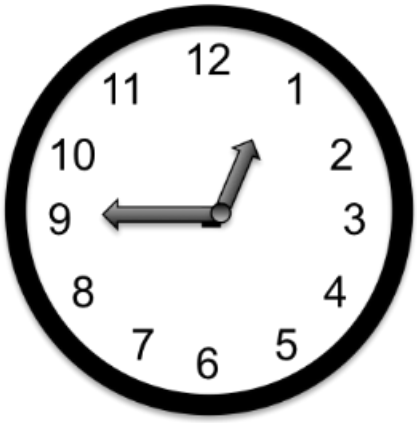

Quarter to 1 or 15
minutes before 1

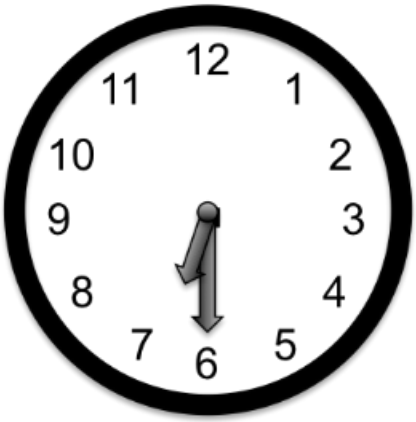

Half past six or 30
minutes past 6

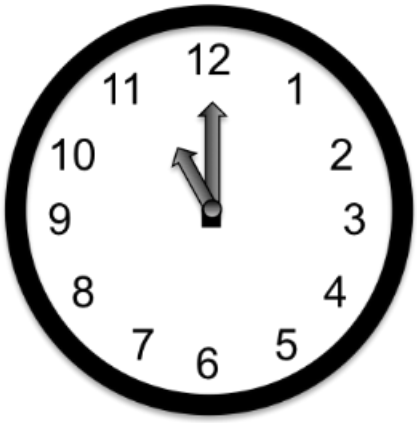

11 0'clock

©Can't Stop Smiling

To the 5 minutes

How do we **say** what time it is?

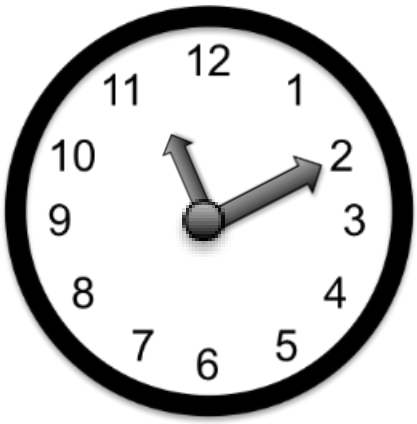

_____

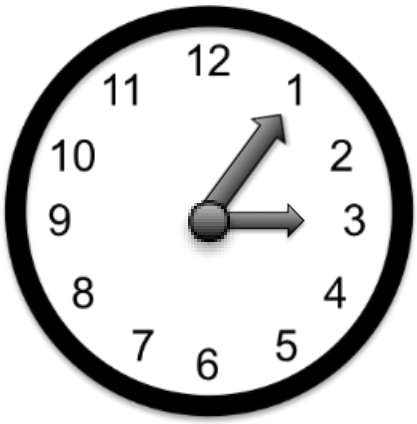

_____

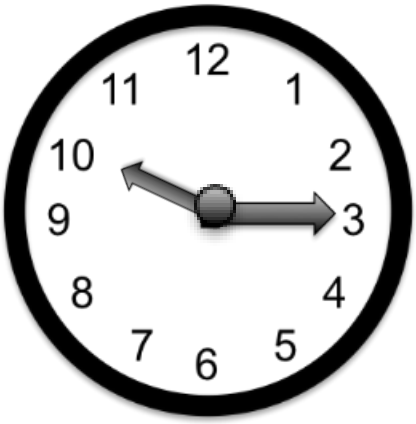

_____

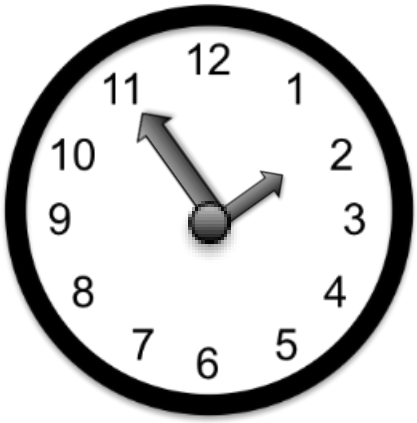

_____

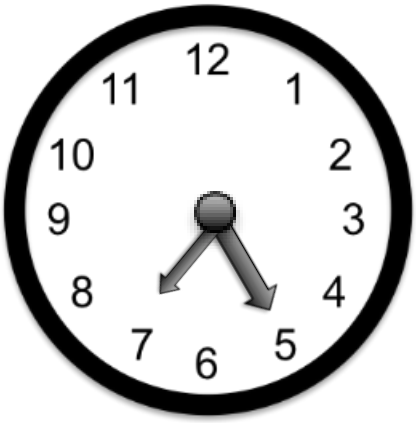

_____

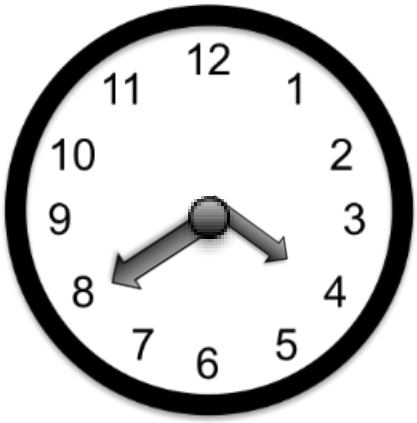

_____

©Can't Stop Smiling

How do we say what time it is?

answers

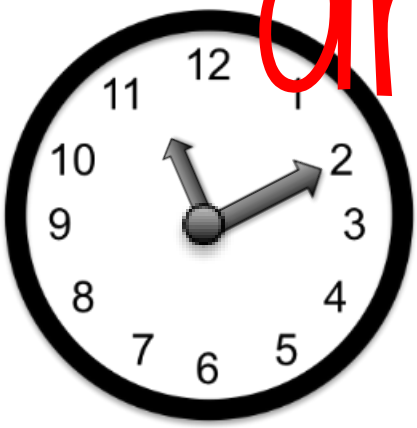

10 minutes past 11

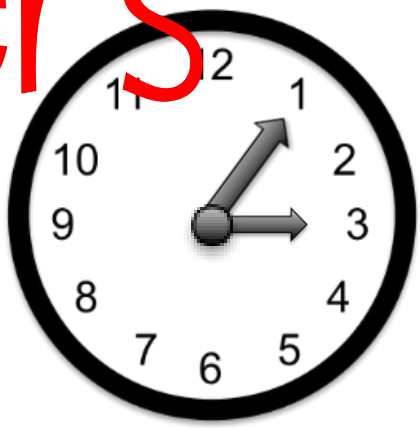

5 minutes past 3

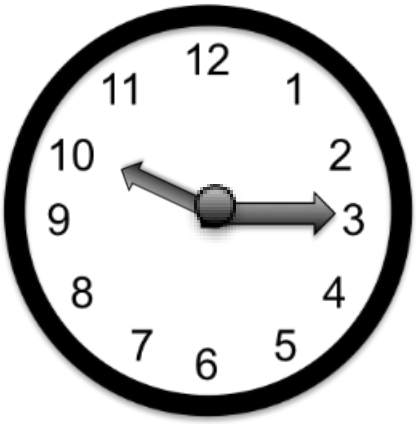

Quarter past 10 or 15 minutes past 10

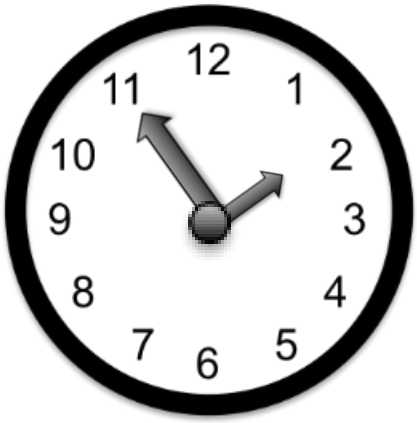

5 minutes to 2

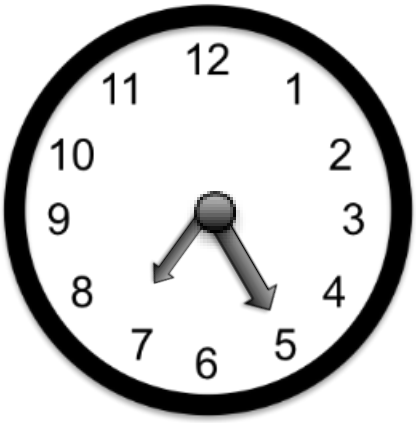

25 minutes past 7

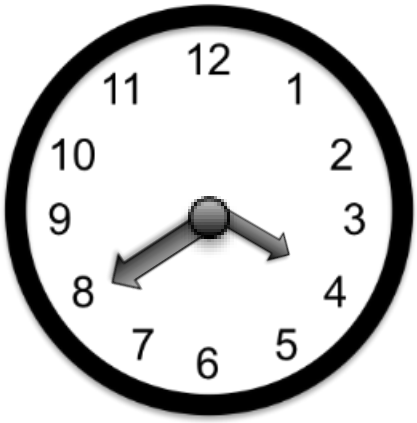

20 minutes to 4

©Can't Stop Smiling

How much time has passed?

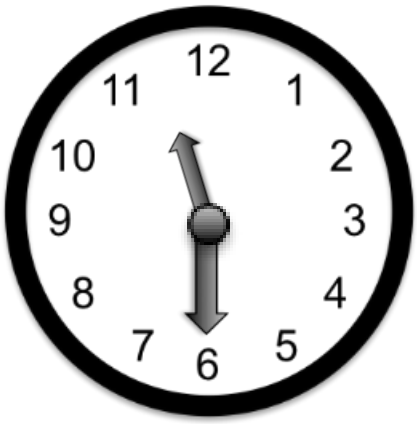

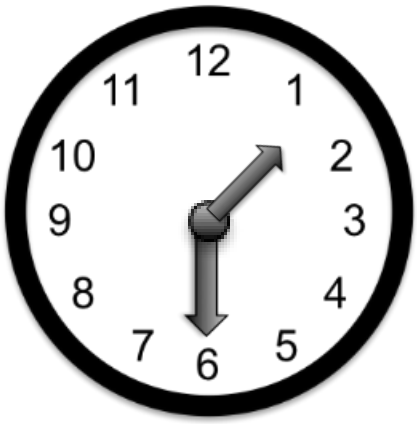

: _____ :

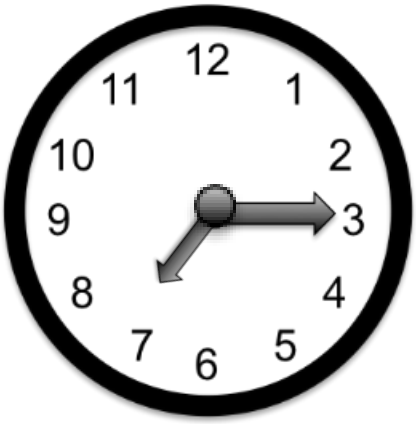

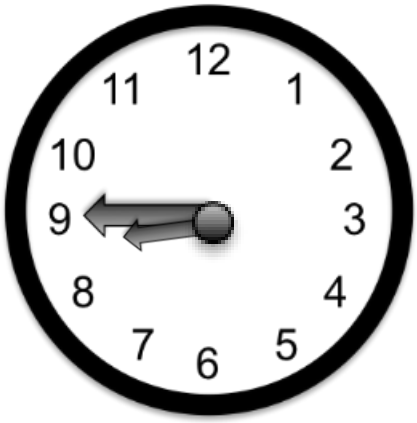

: _____ :

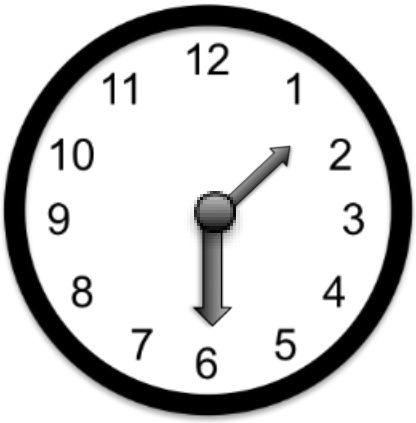

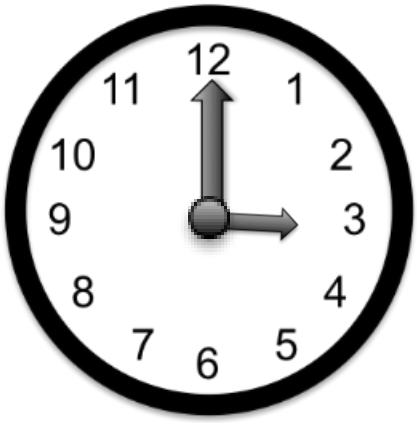

: _____ :

©Can't Stop Smiling

How much time has passed?

answers

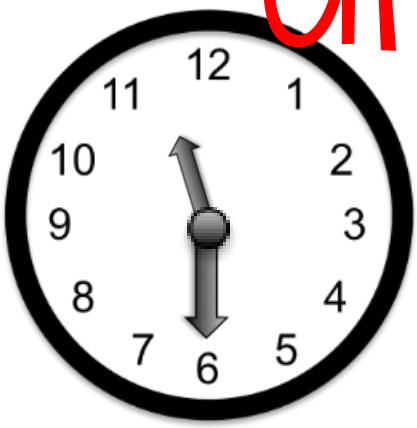

11 : 30

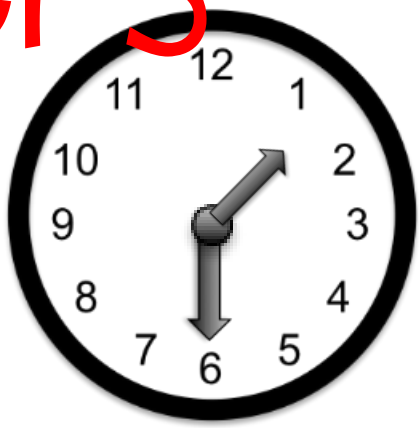

1 :30

2 hours

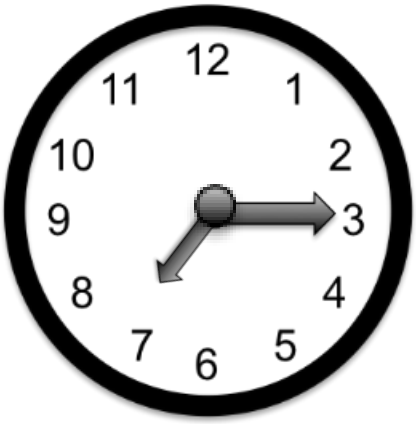

7 :15

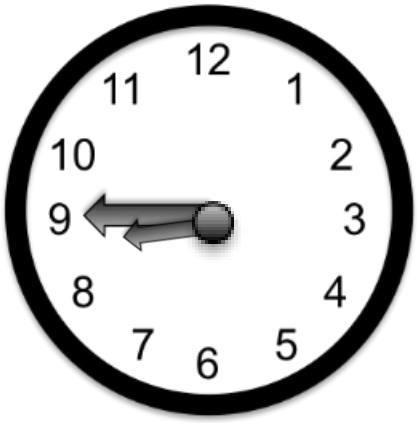

8 :45

1 hour 30 minutes

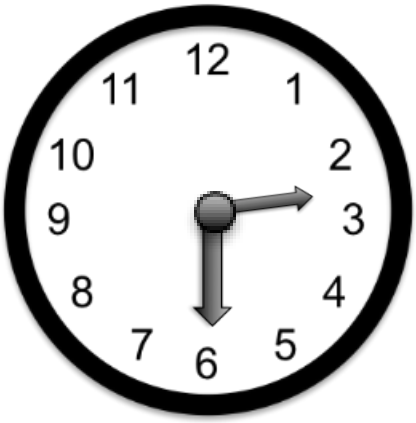

2 :30

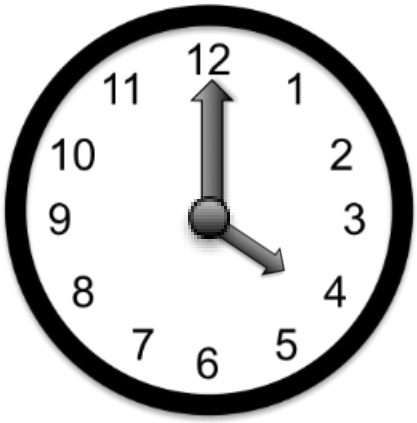

4:00

1 hour 30 minutes

©Can't Stop Smiling

Thanks so much for downloading my product! Please feel free to email me with feedback at 2106sunshine@gmail.com. Please visit my store at http://teacherspayteachers.com/store/can't-stop-smiling

I hope I have helped you in some small way!

You might also like:

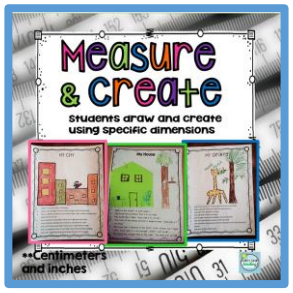

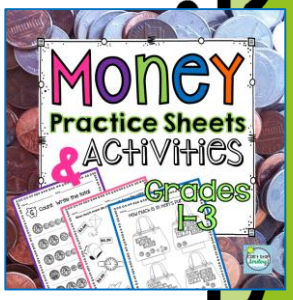

Credits:

Mycutegraphics.com

Kimberly Geswein Fonts

Creative Clips Digital Clipart Created by Krista Wallden

Graphics from the Pond

Thank you!

Click here to follow my store!

Can't Stop Smiling!